13 बताओ कितने

0120CH13

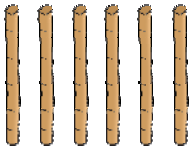

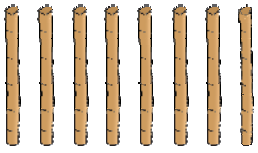

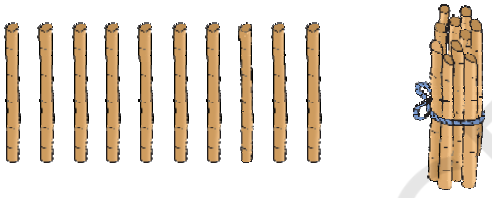

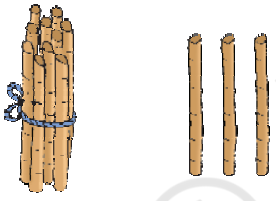

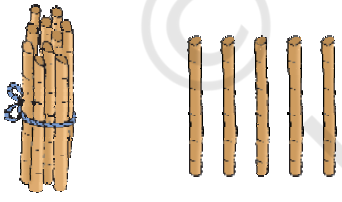

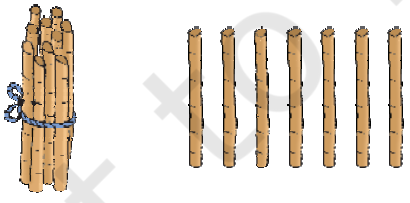

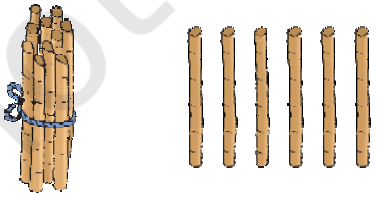

तीलियों की संख्या लिखिए।

© NCERT not to be republished

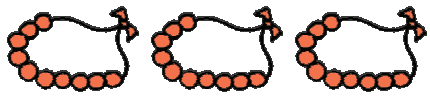

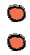

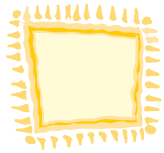

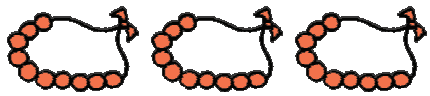

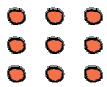

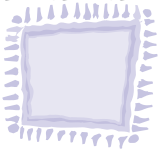

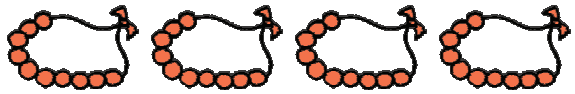

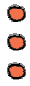

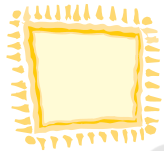

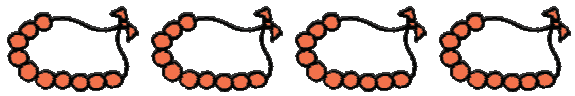

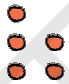

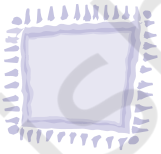

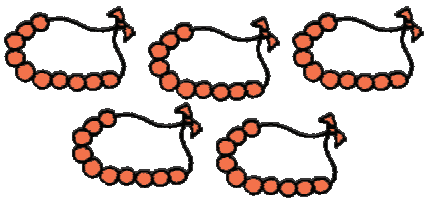

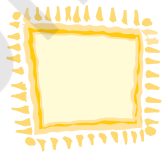

बताओ कितने मनके हैं?

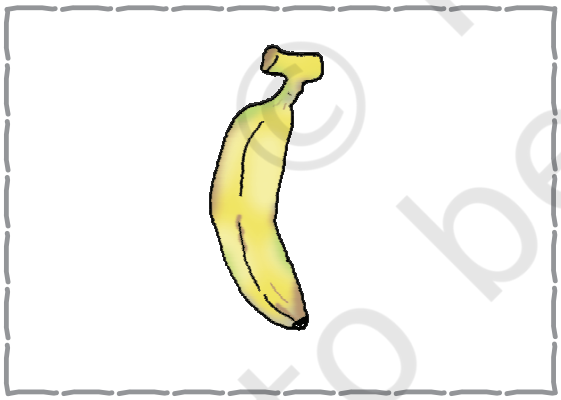

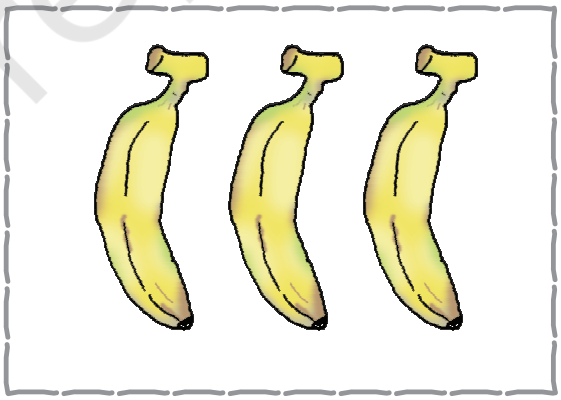

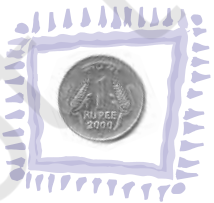

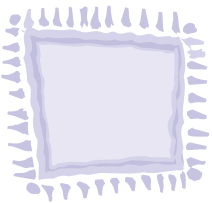

केलों का मूल्य कितना होगा?

© NCERT not to be republished

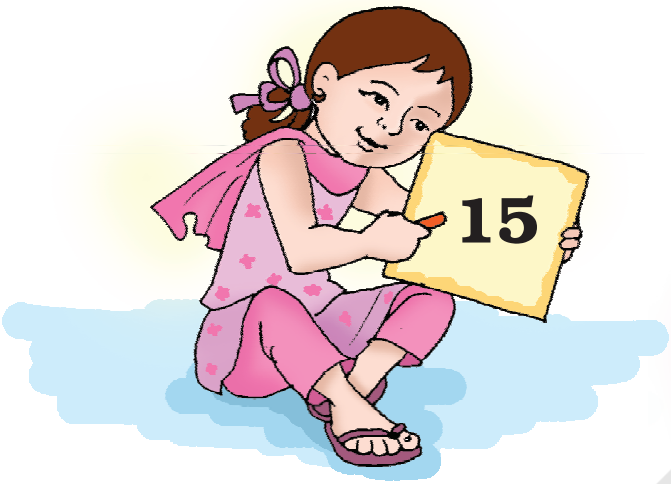

संख्या का नाम लिखिए।

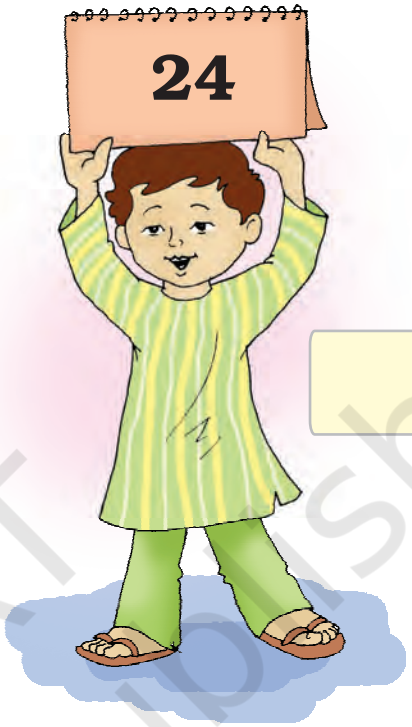

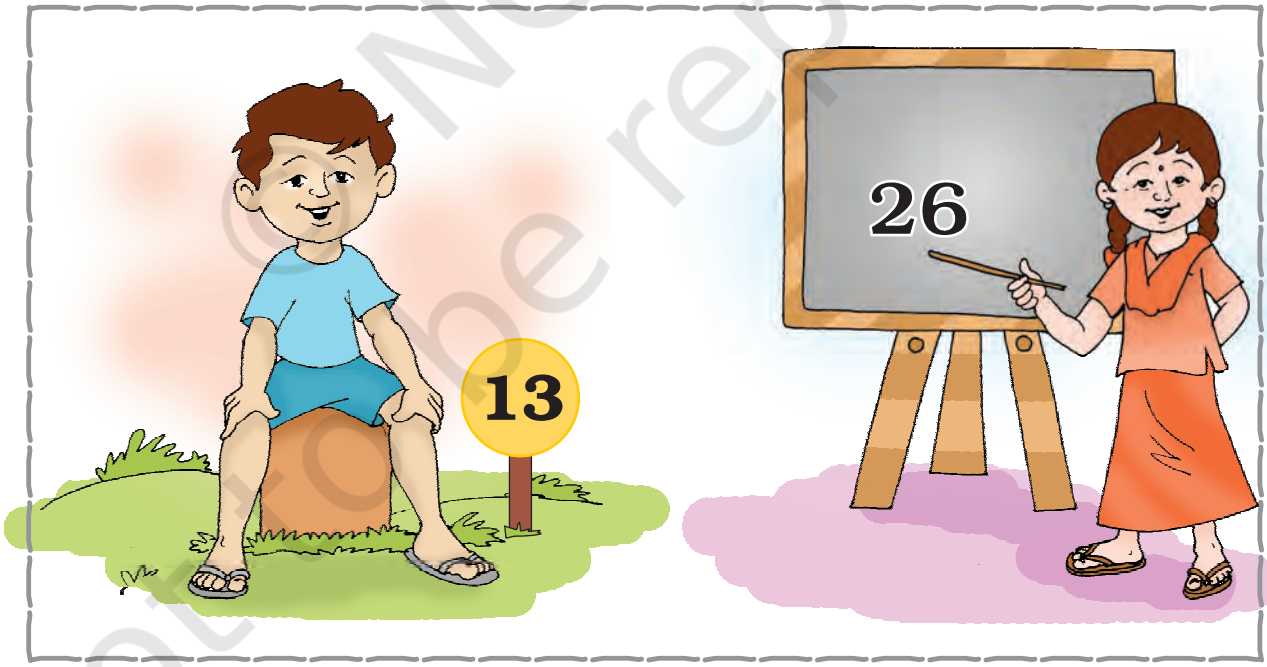

कितनी दहाइयाँ?

कौन सी संख्या बड़ी है?

© NCERT not to be republished

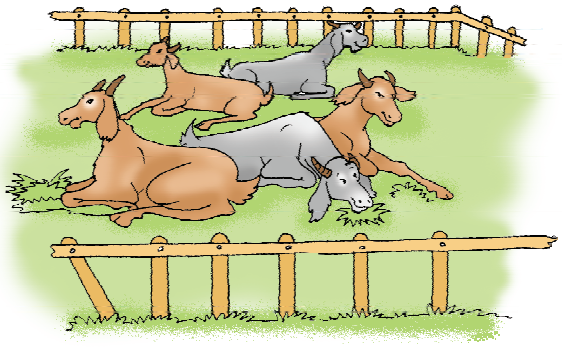

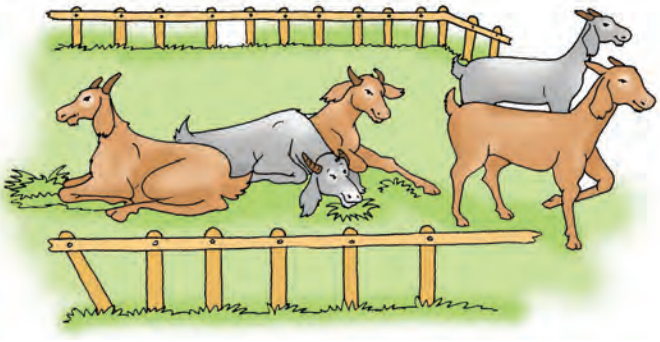

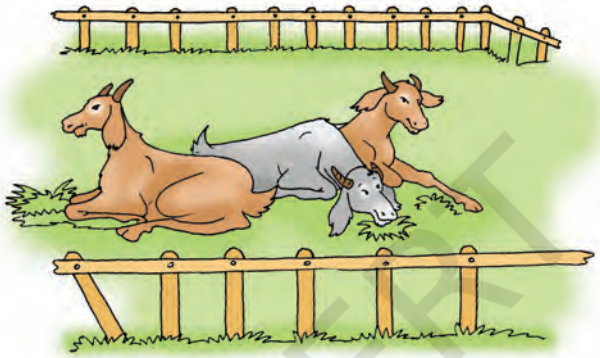

चित्रों की सहायता से कहानी बनाइए और कक्षा में सुनाइए।

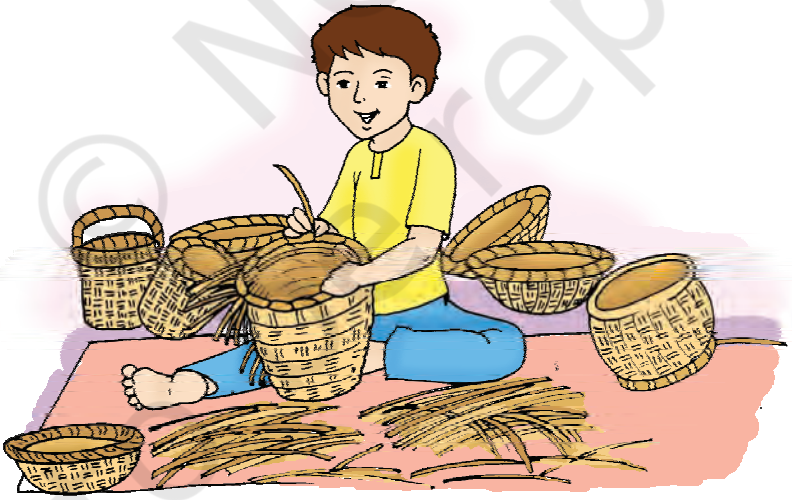

बिल्लू

© NCERT not to be republished